Vilket drag spelade vit?

(Ställ upp ställningen på ett schackbräde.
Försök att utföra det drag vit spelade.)

1)

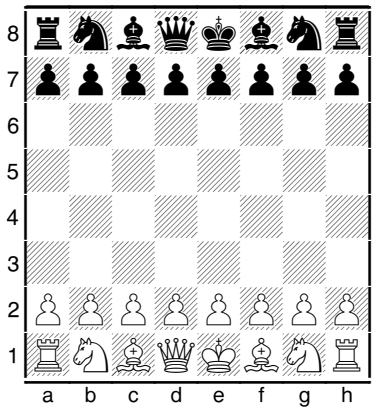

1.e2-e4

2)

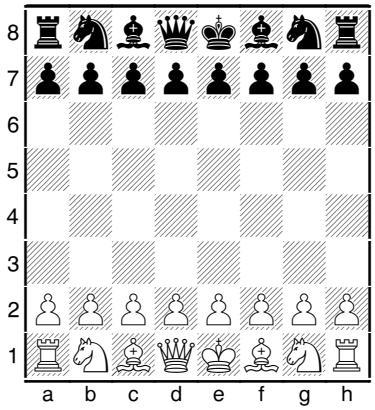

1.Sg1-f3

3)

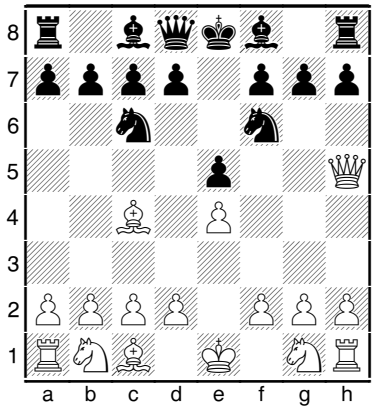

4.Dh5xf7 schack och matt.

4)

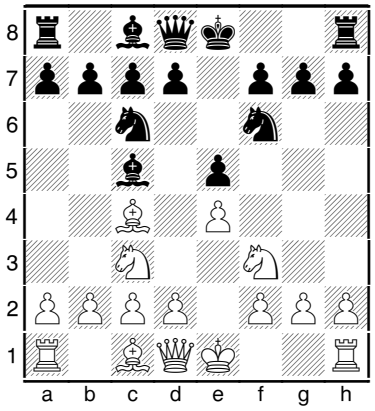

5.0-0

5)

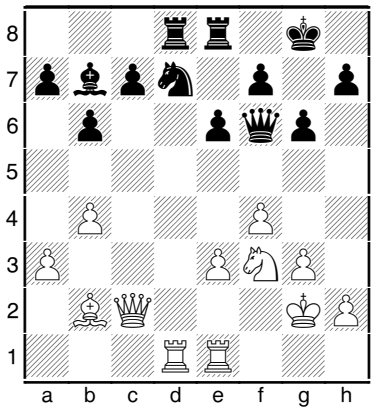

16.Dc2xc7
(Vilket drag borde vit ha spelat i stället?)

6)

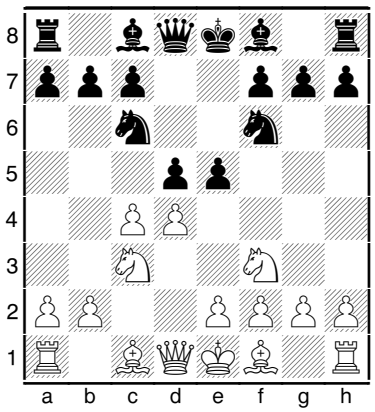

5.Sc3xd5

Svar: Vilket drag spelade vit?

1)

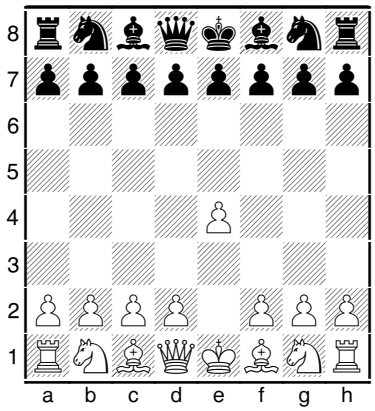

2)

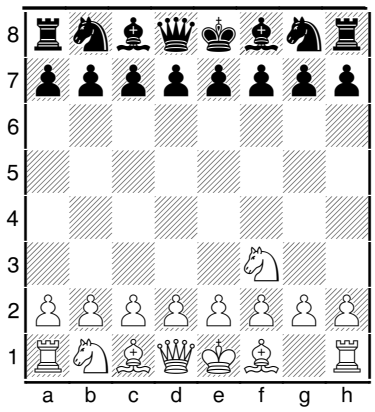

3)

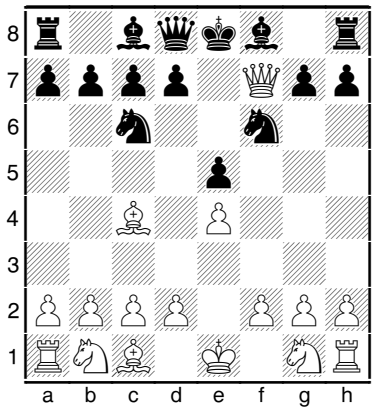

4)

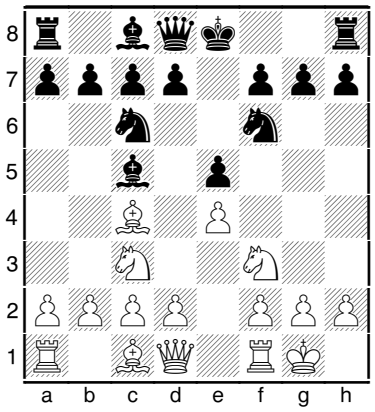

5)

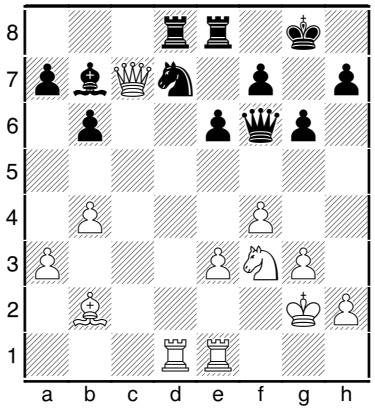

(Vit borde ha spelat 16.Lb2xf6 istället.)

6)

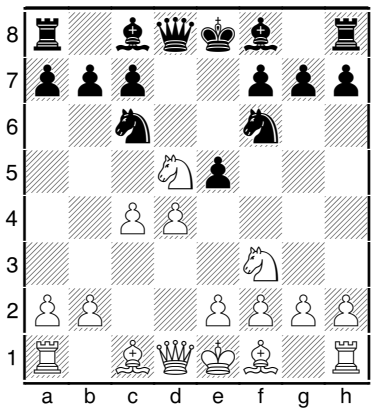